SCIENCE ACTIVITY

Identify Living and Non-Living Things

- Identify each item iif it is **LIVING** or **NON-LIVING** things. Write your answer on the box provided.

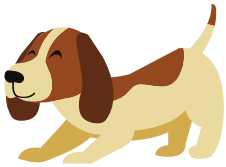

1 _____

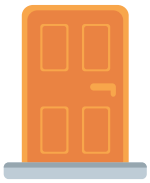

2 _____

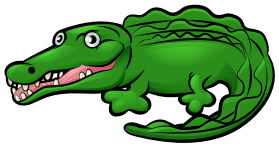

3 _____

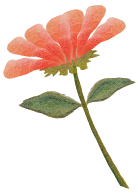

4 _____

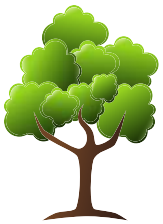

5 _____

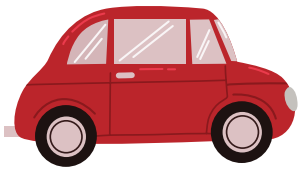

6 _____

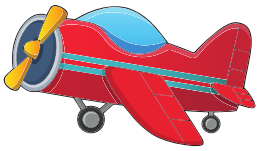

7 _____

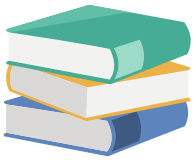

8 _____

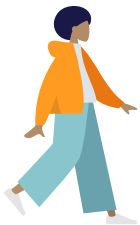

9 _____

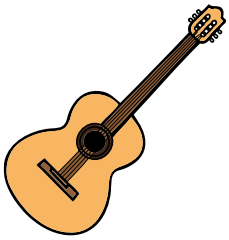

10 _____

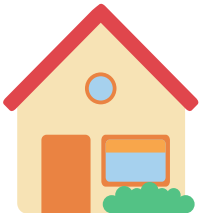

11 _____

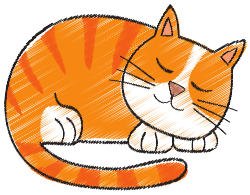

12 _____

ANSWER KEYS

1. Living
2. Non-living
3. Living
4. Living
5. Living
6. Non-living
7. Non-living
8. Non-living
9. Living
10. Non-living
11. Non-living
12. Living

SCIENCE ACTIVITY

Identify Living and Non-Living Things

- Identify each item iif it is **LIVING** or **NON-LIVING** things. Write your answer on the box provided.

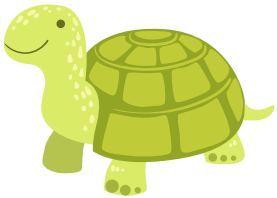

1 _____

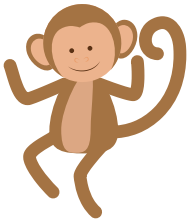

2 _____

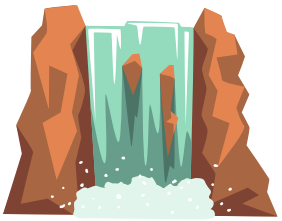

3 _____

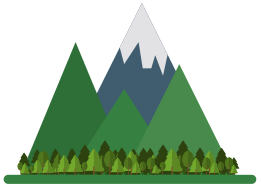

4 _____

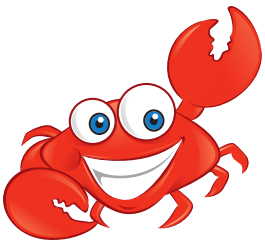

5 _____

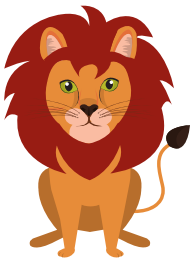

6 _____

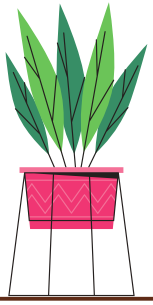

7 _____

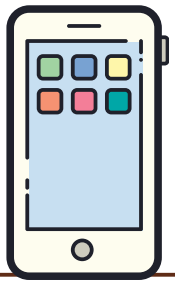

8 _____

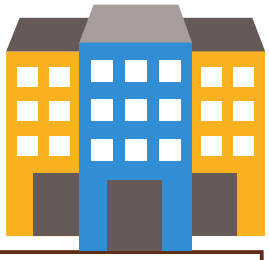

9 _____

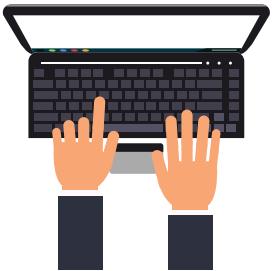

10 _____

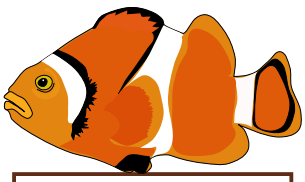

11 _____

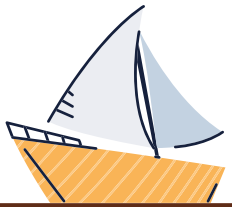

12 _____

ANSWER KEYS

1.Living
2.Living
3.Non-Living
4.Non-Living
5.Living
6.Living
7.Living
8.Non-Living
9.Non-Living
10.Non-Living
11.Living
12.Non-Living

SCIENCE ACTIVITY

Knowing The Parts

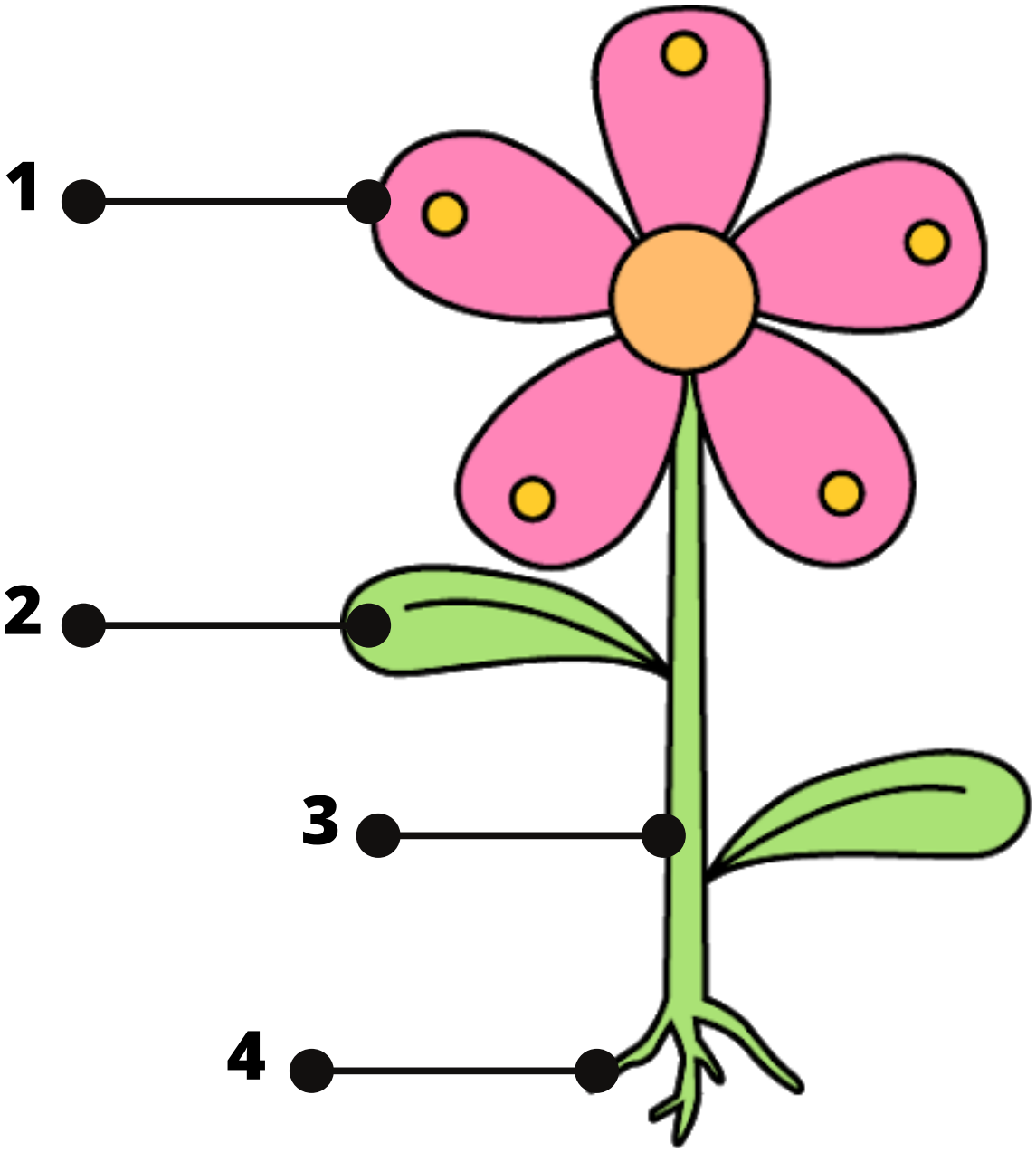

- Identify each parts of the **FLOWER** by choosing the correct answer given below.

• Stem	• Leaf
• Flower	• Roots

ANSWER KEYS
1.Flower
2.Leaf
3.Stem
4.Roots

SCIENCE ACTIVITY

Knowing The Parts

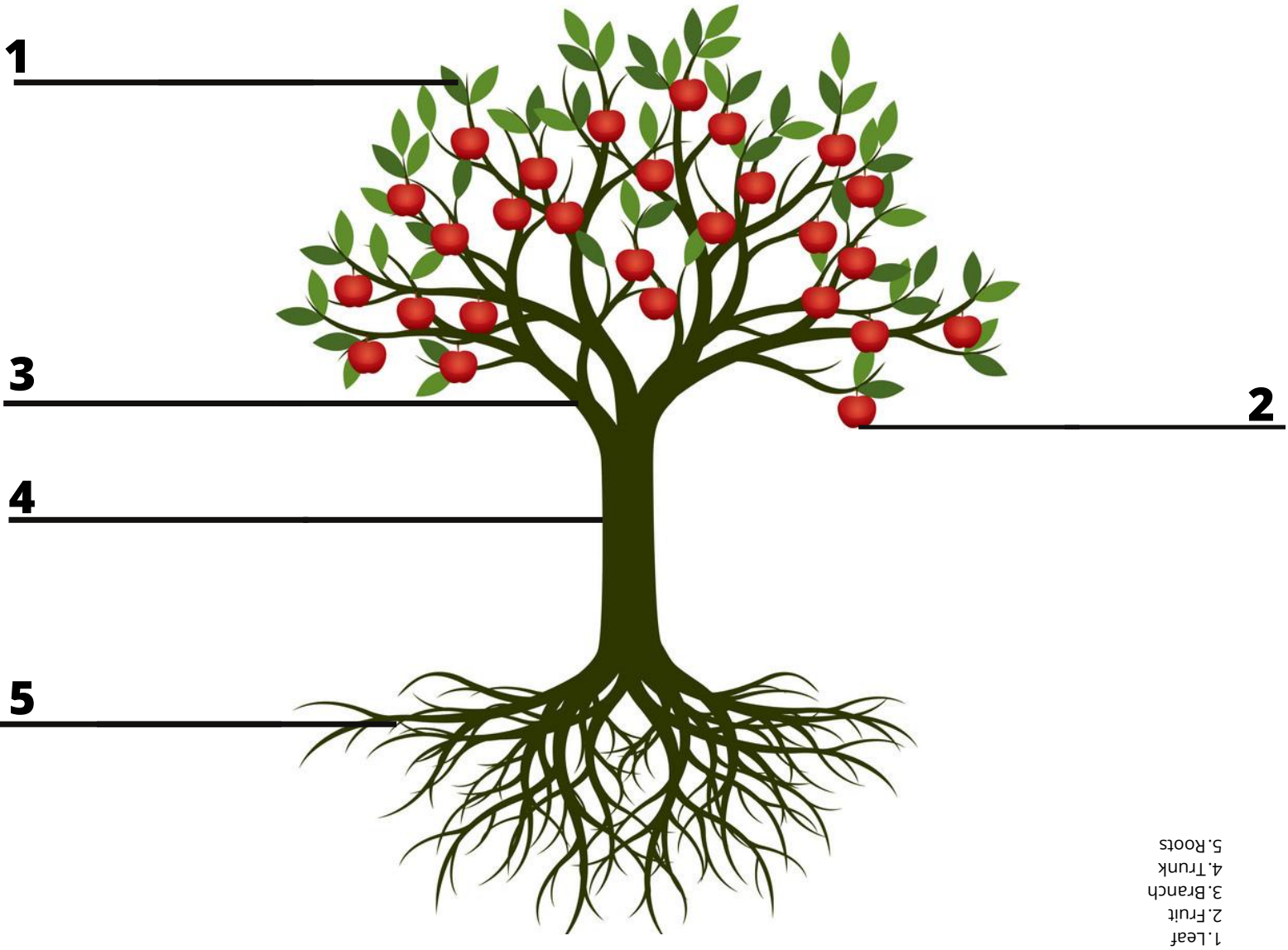

- Identify each parts of the **TREE** by choosing the correct answer given below.

• Roots • Trunk	• Leaf • Branch	• Fruit

ANSWER KEYS
1.Leaf
2.Fruit
3.Branch
4.Trunk
5.Roots